# Statistics Tutorial, Formula Applications and TI-36 Instructions

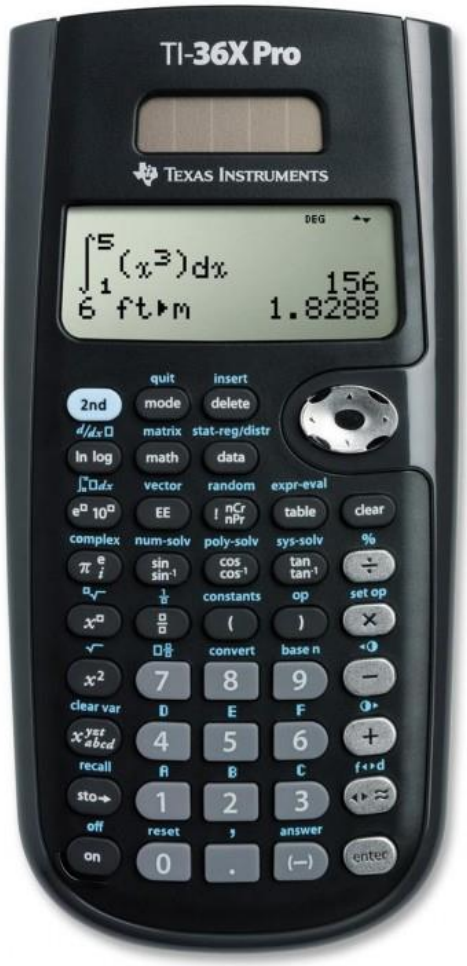


*Revision 07/25/2018*

ACADEMIC SUPPORT CENTER
SUCCESS STARTS HERE.

# Table of Contents


Page

Chapter 1

***Statistical Literacy and Critical Thinking*** 4

- ✓ Parameter and Statistic
- ✓ Quantitative Data and Categorical Data
- ✓ Discrete vs Continuous Data
- ✓ Identify a Population

Chapter 2 and 3

- ✓ Edit Feature for the Calculator 5
- ✓ Descriptive Statistics for one set of raw data 6
- ✓ Using the calculator for Statistics for one set of raw data 7
- ✓ Summary statistics for one set of data with Frequency distribution 8
- ✓ Using the calculator for one set of data with Frequency distribution 9

Chapter 4

***Basic Concepts of Probabilities***

- ✓ Criteria for probabilities 10
- ✓ Relative frequency probability 10
- ✓ Multiplication Rule 10
- ✓ Factorial, Permutations and Combinations 11
- ✓ Statistical Thinking 12
- ✓ Calculating Odds 13

Chapter 5

- ✓ Parameters for Binominal Distribution 14
- ✓ Binomial probability Distribution Values 15

Chapter 6

- ✓ Standard Normal Z Score Probabilities 17
- ✓ IQs Z Score Probabilities 17
- ✓ IQs Z Score Sample Probabilities 18
- ✓ Probability (finding a Z-score given a shaded area) 19

Chapter 7

- ✓ Finding Critical Values 20
- ✓ Finding Confidence Intervals E for a Proportion 21
- ✓ Finding Confidence Intervals E for a Mean (Known $\sigma$) 21
- ✓ Finding Confidence Intervals E for a Mean (Unknown $\sigma$) 21
- ✓ Determine Minimum Sample Size 22

Chapter 8


- ✓ Statistical Hypothesis 23
- ✓ Types of Hypothesis Tests 24
- ✓ Acceptance/rejection chart 24
- ✓ Hypothesis Tests for Proportions 25
- ✓ Using the T – Chart 26
- ✓ P-value for a one tail test 26
- ✓ Hypothesis Tests for a Mean (unknown σ) 27

ACADEMIC SUPPORT CENTER
SUCCESS STARTS HERE.

# Chapter 1

## Statistical Literacy and Critical Thinking

### Parameter and Statistic "What is a parameter, and what is a statistic?

*A parameter is a numerical measurement describing some characteristic of a* ***population. (p with p)***

*A statistic is a numerical measurement describing some characteristics of a* ***sample. (s with s)***

### How do quantitative data and categorical data differ?

*Quantitative data consists of* ***numbers*** *representing counts or measurement.*

*Categorical data can be separated into different categories' that are distinguished by some characteristic that is* ***not numerical****.*

### How do discrete and continuous data differ?

The numbers of people surveyed in each of the next several Gallup polls

*Discrete because it is quantitative and the answer will be countable*

The exact heights of individuals in a sample of several statistics students

*Continuous because there can be numerous results. Heights can be anywhere from 1 to 8 feet*

The number of Super Bowl football games that must be played before one of the teams scores exactly 75 points

*Discrete because it is quantitative.*

### Identifying the Population

In a Gallup poll of 1010 adults in the United States, 55% of the respondents said that they used local TV stations daily as a source of news. Is the 1010 value a statistic or a parameter? Is the 55% value a statistic or a parameter? Describe the population.

*The values of 1010 and 55% are both statistics because they are based on a sample.*

*The population would consist of all adults in the United States.*

ACADEMIC SUPPORT CENTER
SUCCESS STARTS HERE.

# Chapter 2 and 3:

## EDIT Feature using the Calculator

***EDIT –*** allows the entry (in columns) and modifications of data to be used with the CALC features.

Press ***Data***

Press Data ***a second time,*** and you may delete data that is already in the list columns. Highlight L to be cleared and hit ***ENTER***.

Clear

1: Clear L1

2: Clear L2

### *Editing lists*

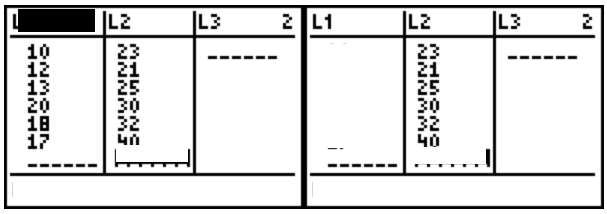

If you want to remove an entry, move the up arrow to the data to be removed and press the ***delete*** button

### *Changing existing entry*

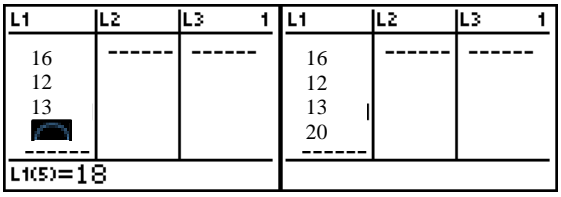

Change the 18 to 20. Press ***Data***
Move the down arrow to the 20. Type18, and hit ***Enter***.

The 18 will replace the 20.

ACADEMIC SUPPORT CENTER
SUCCESS STARTS HERE.

## *Descriptive Statistics for one set of Raw Data*

Find the midrange, mean, median, and mode for the given sample data.

Listed below are the ages of motorcyclists when they were fatally injured in 18 traffic crashes.

| | | | | | | | | |
|---|---|---|---|---|---|---|---|---|
| 17 | 38 | 27 | 14 | 18 | 34 | 16 | 42 | 28 |
| 24 | 40 | 20 | 23 | 31 | 37 | 21 | 30 | 25 |

14 16 17 18 20 21 23 24 25 27 28 30 31 34 37 38 40 42

*Midrange* $\frac{42+14}{2} = 28$

*Median* $\frac{25+27}{2} = 26$

*Mean* $\frac{\sum n}{n} = 26.9 = 27$

*Mode* None

ACADEMIC SUPPORT CENTER
SUCCESS STARTS HERE.

# *Using the Calculator*

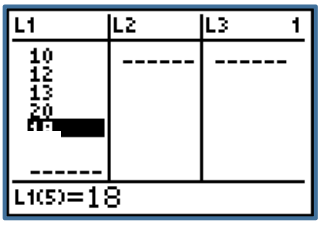

***Given 5 numbers determine the mean, median, and mode***

Clear

Press ***Data*** If data exists in any columns

Press ***Data again***

1: Clear L1

2: Clear L2

Clear the home screen by high lighting each L that has data and hitting the ***ENTER*** button

Press ***Data*** again Enter all numbers into L1. Press ***ENTER*** after each entry until all the numbers are inputted.

(10,12,13, 20,18)

Once all data is entered.

Press ***2nd DATA [STAT_REG_DISTR].***

***Scroll down to 2: 1-Var Stats***

1-Var Stats
Data: L1 L2 L3
FRQ: one L1 L2 L3

Press ***ENTER***.

L1 should be high-lighted on the List. If another List is to be used use the right arrow to move to that list. ***FRQ*** should be high-lighted *one*

Use the down arrow to scroll down to ***CALC***.

List: L1
FRQ: one
CALC

Press ***ENTER*** for the results.

**1-Vars Stats: L1, 1**
1: n = 5
*2: $\bar{x}$ =14.6*
3: Sx = 4.219004622
4: σx=3.77592453
5: ∑ *x*= 73
6: $\sum x^2 = 1137$
7: Min x = 10
8: Q1 = 11
9: Med = 13
Q3 = 19
Max x = 20

ACADEMIC SUPPORT CENTER
SUCCESS STARTS HERE.

# *Summary Statistics for one set of Raw Data using Frequency Distribution*

## *Statistical Literacy and Critical Thinking*

A set of data has a maximum value of 74, a median value of 61, and a minimum value of 48.

Use the range rule of thumb to estimate the standard deviation, rounding to the nearest tenth.

$$s = \frac{range}{4} = \frac{74-61}{4} = \frac{13}{4} = 3.25 = 3.3$$

## Analysis of Frequency Distribution

Identify, the class width, class midpoints and class boundaries.

| Age (years) | Frequency | ***Mid points*** | ***Class boundaries*** |
|---|---|---|---|
| 9-11 | ***3*** | ***10*** | ***8.5 – 11.5*** |
| 12-14 | ***2*** | ***13*** | ***11.5 – 14.5*** |
| 15-17 | ***5*** | ***16*** | ***14.5 – 17.5*** |
| 18-20 | ***3*** | ***19*** | ***17.5 –20.5*** |
| 21-23 | ***6*** | ***22*** | ***20.5 – 23.5*** |
| 24-27 | ***4*** | ***25*** | ***23.5 – 26.5*** |

***Class width = 3 (12 - 9)***
*The difference between the first numbers of two consecutive class intervals.*

***Class midpoints =*** $\frac{11+9}{2}$ ***= 10***
*The midpoint of a class is the sum of the first and last number in the class divided by 2.*

***Class boundaries***
*The sum of the last number and first number of two consecutive class intervals divided by 2.* $\frac{11+12}{2}$ ***= 11.5***

*Is it possible to identify the actual age of the 5 people in age from 15 – 17 years?*

*No! The upper and lower limits include the specific ages. You know 5 people have ages between 15– 17 years, but you do not know their actual age.*

ACADEMIC SUPPORT CENTER
SUCCESS STARTS HERE.

## *Using the Calculator*

***Given 6 class midpoints and there related frequencies, determine the mean, median, and mode.***

Press ***Data***

Press ***ENTER,***

Clear the home screen (see ***EDIT*** instructions page 4)
Press ***Data***
Press ***Enter***

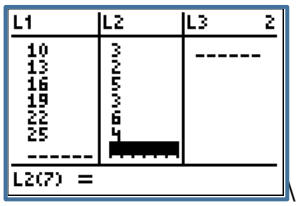

Enter the class midpoints of your data into L1 (10, 13, 16, 19, 22, 25).

Enter the frequencies of your class midpoints into L2 (3, 2, 5, 3, 6, 4).

Once all data is entered.

Press ***2nd DATA [STAT_REG_DISTR].***

STAT-REG/DITR
2: 1 Var Stats

Scroll down to: ***2: 1-Var Stats*** Press ***ENTER***

1-Var Stats
Data: L1 L2 L3
FRQ: one L1 L2 L3

L1 should be highlighted

FRQ right scroll to L2

List: L1
FRQ: L2
CALC

Use the down arrow to scroll down to ***CALC***.

Press ***ENTER for results***

1-Vars Stats
*1: n =23*
*2: $\bar{x}$ =18.47826087*
3: Sx = 5.007898899
4: σx=4.897821740
5: ∑ *x*= 425
6: $\sum x^2 = 8405$
7: min x = 10
8: Q1 = 16
9: Med = 19
Q3 = 22
Max x = 25

Press the down arrow to see the remainder of the output.

ACADEMIC SUPPORT CENTER
SUCCESS STARTS HERE.

# Chapter 4:

## Basic Concepts of Probability

### Criteria for a Probability

Which of the following values may NOT be a probability?

a) $\frac{1}{3}$ b) -1 c. 0.87 d) 1.01 e) 75%

***b and d Probabilities cannot be minus or >1***

### Relative Frequency Probability

If a person is randomly selected, find the probability that his or her birthday is October 17. Ignore leap years.

$$P(A) = \frac{number\ of\ times\ A\ occurred}{number\ of\ times\ trial\ was\ repeated} = 1/365$$

If a person is randomly selected, find the probability that his or her birthday is in October (has 31 days)

$$P(A) = \frac{number\ of\ times\ A\ occurred}{number\ of\ times\ trial\ was\ repeated} = 31/365$$

### Multiplication Rule

A set of digits {0, 1, 2, 3, 4, 5, 6, 7} will be used to create a five-digit code. How many five-digit codes can be created if…

a. there are ***no restrictions***? $8^5$ ***= 32768***

*b.* the digits may ***not be repeated***? ***8 X 7 X 6 X 5 X 4 = 6720***

c. the code must ***begin with a 3 and the digits may be repeated***? $8^4$ ***= 4096***

Two different cards are drawn from a standard deck of 52 cards. What is the probability that the first card is a king and the second card is a queen?

$$\frac{4\ kings}{52}\ x\ \frac{4\ queens}{51} = \frac{16}{2652} = .00603$$

A box of marbles has 3 yellow marbles, 2 green marbles, and 5 red marbles. Suppose that two marbles are selected without replacement. What is the probability that neither selected marble is green?

$$\frac{8}{10}\ x\ \frac{7}{9} = \frac{56}{90} = .6222$$

ACADEMIC SUPPORT CENTER
SUCCESS STARTS HERE.

| | |
|---|---|
| ***Factorial n!***<br><br>***Find the value of 5! =5 x 4 x 3 x 2 x 1 = 120***<br><br>***Using the calculator***<br><br>First enter "n" (5), then select button ***!*** $_nC_r$ $_nP_r$ then hit ***ENTER.*** | 5!: |
| Then hit ***ENTER*** again and the answer 120 appears | 5! 120 |

| | |
|---|---|
| ***Permutations nPr***<br><br>If a president and vice president are to be selected from 5 committee members how many permutations can be selected. In this example order is important so we use ***Permutations*** $_nP_r$<br><br>$_5P_2 = \frac{5!}{(5-2)!} = \frac{5\ x\ 4\ x\ 3\ x\ 2\ x 1}{3\ x\ 2\ x\ 1} = \frac{120}{6} = 20$<br><br>***Using the calculator***<br><br>First enter "n"(5), then select button ***!*** $_nC_r$ $_nP_r$ three times ***nPr*** and hit ***ENTER*** | :<br>5 $_nP_r$ |
| Press 2 and hit ***ENTER*** again and the answer 20 appears | $_5P_2$ ANS 20 |

| | |
|---|---|
| ***Combinations*** $_nC_r$<br><br>If 3 committee members are select from 5 employees how many combinations can be selected. In this example order is not important so we use ***Combinations =*** $_nC_r$<br><br>$_5C_3 = \frac{5!}{(5-3)!(3!} = \frac{5\ x\ 4\ x\ 3\ x\ 2\ x 1}{2\ x\ 1 x\ 3\ x\ 2\ x\ 1} = \frac{120}{12} = 10$<br><br>***Using the calculator***<br><br>First enter "n"(5), then select button ***!*** $_nC_r$ $_nP_r$ twice hit ***ENTER*** | Prb:<br>5 $_nC_r$ |
| Press 3 and hit ***ENTER*** again and the answer 10 appears | $_5C_3$ ANS 10 |

ACADEMIC SUPPORT CENTER
SUCCESS STARTS HERE.

## *Statistical Thinking*

During a certain week the number of late and on-time flights were counted for three airlines.

| | Number of On-time Flights | Number of Late Flights | Total |
|---|---|---|---|
| Southern Airlines | 34 | 11 | 45 |
| Statewide Airlines | 28 | 3 | 31 |
| Westward Airlines | 30 | 8 | 38 |
| Total | 92 | 22 | 114 |

What is the probability that the flight was a Westward Airlines flight and was late?

$\frac{8}{114} = .0702$

What is the probability that the flight was late, ***given*** that the flight was on Westward Airlines?

$\frac{8}{38} = .2105$

An experiment has a sample space given by S = {1,2,3,4,5,6,7,8,9,10}. The events D, E, and F are defined as D= {1,2,3,4}, E = {2,4,6,8,10}, and F = {3,5,7}.

Assume each outcome is equally likely:

Are events D and E disjoint (mutually exclusive)? **No**

Are events D and F disjoint (mutually exclusive)? **No**

Are events E and F disjoint (mutually exclusive)? **Yes**

Determine whether events G and H are independent or dependent.

G: Joe forgets to set his alarm clock. H: Joe is late for work the next day. **Dependent**

G: Milk is on sale. H: Notebook paper is on sale. **Independent**

G: A student earns an "A" in English 1. H: A student in English 1 is a girl. **Independent**

ACADEMIC SUPPORT CENTER
SUCCESS STARTS HERE.

## *Calculating Odds*

A box contains 6 white chips, 3 blue chips, 2 yellow chips, and 1 green chip. A player randomly selects one chip from the box. If the player selects a blue chip, he/she wins $3. If the player selects any other color chip, he/she loses $1

Find the players odds of winning? odds = $\frac{\#\,favorable}{\#\,unfavorable} = \frac{3}{9} = \frac{1}{3}$ 1:3

Find the player's expected value? $u = \sum x \bullet P(x)$ = 3($\frac{3}{12}$) + -1($\frac{9}{12}$) = 0

When you give a casino $5 for a bet on the "pass the line" in the game of craps, there is a 244/495 probability that you will win $5 and a 251/495 probability that you will lose $5.

What are your odds of winning? odds = $\frac{\#\,favorable}{\#\,unfavorable}$ = 244:251

What is your expected value? $u = \sum x \bullet P(x)$ = 5($\frac{244}{295}$) + -5($\frac{251}{495}$) = -.0.0707cents

In the long run, how much do you lose for each dollar bet? $\frac{-0.0707}{5} = -0.014 = 1.4\ cents$

ACADEMIC SUPPORT CENTER
SUCCESS STARTS HERE.

## Chapter 5:

## Parameters for Binomial Distribution

| ***Among 945 births, there were 879 girls born to parents. Assuming boys and girls are equally likely, find the mean and standard deviation for the number of girls born in this group of 945 babies.*** |
|---|
| $u = n \bullet p$ *mean binomial*<br>$\sigma = \sqrt{n \bullet p \bullet q}$ *standard deviation binomial*<br>$\sigma^2 = n \bullet p \bullet q$ *variance binomial* |
| For this example, n = 945 and p = 0.50 q = 0.50<br>*Mean:* $u = n \bullet p$ $u = 945 \bullet 0.50 = 472.5$ girls<br>*Standard Deviation:* $\sigma = \sqrt{945 \bullet .5 \bullet .5} = 15.3704 = 15.4$ girls<br>*variance binomial* $\sigma^2 = n \bullet p \bullet q$ = $945 \bullet 0.50 \bullet 0.50$ = 236.25 |
| ***Find the minimum usual number and maximum usual number of girls born in this group of 945.*** |
| *Minimum usual value:* μ - 2σ = 472.5 – 2(15.4) = 441.7 girls<br>*Maximum usual value:* μ + 2σ = 472.5 + 2(15.4) = 503.3 girls |

ACADEMIC SUPPORT CENTER
SUCCESS STARTS HERE.

## *Binomial Probability Distribution Values*

| | |
|---|---|
| ***Find the probability that 2 successes will occur out of 5 trials if the probability of success is 0.3.***<br><br>$P(x) = \frac{n!}{(n-x)!x!} \bullet p^x q^{n-x}$ *binomial probability*<br>*Q = 1.0 – p = 1.0 - .3 = .7*<br>$P(2) = \frac{5!}{(5-2)!2!} \bullet .3^2.7^3 = .3087$ | |
| ***Using the calculator:***<br><br>Press ***2nd DATA [STAT_REG_DISTR].***<br><br>***Scroll right to DISTR***<br><br>Scroll down to ***4:binompdf.*** Press ***ENTER***<br><br>***Single should be highlighted. Hit down arrow.*** | DISTR<br>4: binompdf( |
| Trials = 5<br><br>P = .30<br><br>x Value = 2 | **Binormalcdf**<br>Trials<br>P:<br>x:value:<br>Calc: |
| Enter **(n, p, x-value)** and **scroll down to *Calc*** and press ***ENTER***. | **Value = 0.3087** |

ACADEMIC SUPPORT CENTER
SUCCESS STARTS HERE.

## *Binomial Probability Distribution Values continued*

*Find the probability that 2 or less successes will occur out of 5 trials if the probability of success is 0.3. That is, find P(x ≤ 2). We need to find the probability of 2, 1, and 0 and add the totals.*

$$P(x) = \frac{n!}{(n-x)!x!} \bullet p^x q^{n-x}$$ *binomial probability*

*Q = 1.0 – p = 1.0 - .3 = .7*

$P(2) = \frac{5!}{(5-2)!2!} \times .3^2 \times .7^3 = .3087$

$P(1) = \frac{5!}{(5-1)!1!} \times .3^1 \times .7^4 = .36015$

$P(0) = \frac{5!}{(5-0)!0!} \times .3^0 \times .7^5 = .16807$

$P(\geq 2) = .3087 + .36015 + .16807 = 0.83692$

| ***Find the probability that 2 or less successes will occur out of 5 trials if the probability of success is 0.3. That is, find P(x ≤ 2).*** | |
|---|---|
| Press ***2nd DATA [STAT_REG_DISTR].***<br><br>***Scroll right to DISTR***<br><br>Scroll down to ***5:binomcdf.*** Press ***ENTER***<br><br>***Single should be highlighted. Hit down arrow*** | DISTR<br>5: binomcdf( |
| Trials = 5<br><br>P = .3<br><br>X Value = 2.0 largest number | **Binormalcdf**<br>Trials<br>P:<br>x:value:<br>Calc |
| Enter **(n, p, x-value)** **scroll down to Calc** and press ***ENTER***. | Value = 0.83692 |

ACADEMIC SUPPORT CENTER
SUCCESS STARTS HERE.

## Chapter 6:

### Standard Normal Z Score Probabilities

Find the probability that a z-score is between -1.5 and 2. That is, find P (-1.5 ≤ z ≤ 2)

Note: $\mu = 0$ because we are talking Standard Normal Distribution
$\sigma = 1$ because we are talking Standard Normal Distribution

$z = \frac{x-u}{\sigma}$ *standard score* $z = \frac{-1.5-0}{1}$ = -1.5 $z = \frac{2-0}{1}$ = 2.0

Probability for Z = -1.5 is .0668 Probability for Z = 2.0 is .9772 P (-1.5 ≤ z ≤ 2) = .9104

### IQs Z Score Probabilities

Adult IQs are normally distributed with μ = 100 and σ = 15. Find the probability that a randomly selected IQ is less than 112. That is, **find P (x < 112).**

$z = \frac{x-u}{\sigma}$ *standard score* $z = \frac{112-100}{15}$ = 0.8 The probability of a Z score of 0.8 is .7881

### IQs Z Score Probabilities

***Adult IQs are normally distributed with μ = 100 and σ = 15. Find the probability that a randomly selected IQ is at least 122. That is, find P(x ≥ 122).***

$z = \frac{x-u}{\sigma}$ *standard score* $z = \frac{122-100}{15}$ = 1.47 The probability of a Z score of 1.47 is .9292

Because we need at least, the *P = 1 -.9292 = .0708*

### IQs Z Score Probabilities

***Adult IQs are normally distributed with μ = 100 and σ = 15. Find the probability that a randomly selected IQ is between 112 and 122. That is, find P(112 ≤ x ≤ 122).***

$z = \frac{x-u}{\sigma} = \frac{122-100}{15}$ = 1.47 The probability of a Z score of 1.47 is .9292

$z = \frac{x-u}{\sigma} = \frac{112-100}{15}$ = 0.8 The probability of a Z score of 0.8 is 7881

*P(112 ≤ x ≤ 122) = .9292 - .7881 = .1441*

ACADEMIC SUPPORT CENTER
SUCCESS STARTS HERE.

### *IQs Z Score Sample Probabilities*

***Adult IQs are normally distributed with μ = 100 and σ = 15. Find the probability if 9 students are randomly selected that one of those selected has an IQ of at least 122. That is, find P (x ≥ 122).***

$\sigma_{\bar{x}} = \frac{\sigma}{\sqrt{n}}$ *central limit theorem (standard error)* $\sigma_{\bar{x}} = \frac{15}{\sqrt{9}} = 5$ $z = \frac{x-u}{\sigma_x}$

$z = \frac{122-100}{5} = 4.4$ ***Probability of .9999*** ***P (x ≥ 122) =1 - .9999 = .0001***

ACADEMIC SUPPORT CENTER
SUCCESS STARTS HERE.

### *Probability (finding a Z-score given a shaded area)*

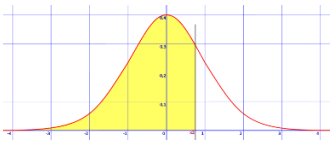

***Given the shaded area is .75. Find the z-score for this area using Positive Z score chart or technology. Z chart shows a Z score of 0.67 for a probability of .75***

*Use*

### *Probability (finding a Z-score given a shaded area)*

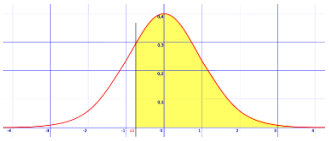

***Given the shaded area is .75. Find the z-score for area to the left of this shaded area using Z score chart or technology.***

***Subtract .75 from 1 to get the unshaded area. 1 - .75 = .25***
***Z chart shows a Z score of -0.67 for a probability of .25***

### *Probability (finding a IQ-score given a shaded area)*

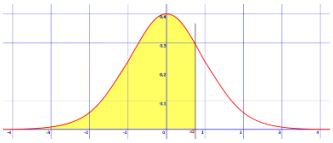

***Adult IQs are normally distributed with μ = 100 and σ = 15. Find the IQ scores for those individuals whose IQ exceed 75% of the population. Z chart shows a Z score of 0.67 for a probability of .75***

$z = \frac{x-u}{\sigma}$ $\quad .67 = \frac{x-100}{15}$ $\quad$ .67(15) = x - 100 $\quad$ x = 110.5 Answer x >IQ score of 110.

## *Chapter 7*

## *Finding the "Critical Value" for a specific "Confidence Level"*

**Example: Find the "Critical Value" for a "Confidence Level of 90%".**

$z_{\alpha/2}$ is also known as the ***critical value for two tailed data.***

1. $\alpha = 1 - confidence\,level = 1 - .90 = .10$
2. $\frac{\alpha}{2} = \frac{.10}{2} = .05$
3. $1 - .05 = .95$
4. After looking up a .95 Confidence level on the Z-score chart (Table A-2), the Critical value Z-score was determined to be 1.645

Therefore the *critical value* of a 90% Confidence Level is 1.645

The table below was developed using the procedure outlined above.

| Confidence Level | Critical Value (Z-score) |
|---|---|
| 0.90 | 1.645 |
| 0.91 | 1.70 |
| 0.92 | 1.75 |
| 0.93 | 1.81 |
| 0.94 | 1.88 |
| 0.95 | 1.96 |
| 0.96 | 2.05 |
| 0.97 | 2.17 |
| 0.98 | 2.33 |
| 0.99 | 2.575 |

ACADEMIC SUPPORT CENTER
SUCCESS STARTS HERE.

## *Finding Confidence Intervals E for a Proportion*

$$E = z_{\alpha/2}\sqrt{\frac{\hat{p}\,\hat{q}}{n}}$$ *proportion ( $\hat{p}$ and $\hat{q}$ are known)*

$$E = z_{\alpha/2}\sqrt{\frac{\hat{p}\,\hat{q}}{n}}$$ *proportion (use* 0.25 when p and q are not known*)*

Sample: A research poll 200 respondents were asked if they felt vulnerable to identity theft. Thirty said yes. Find the confidence interval given a confidence level of 95%.

.

N = 200 x = 30 confidence interval of 95% $z_{\alpha/2} = 1.96$ $p = \frac{30}{200} = .15$ $q = 1 - .15 = .85$

$$E = z_{\alpha/2}\sqrt{\frac{\hat{p}\,\hat{q}}{n}} = 1.96\sqrt{\frac{.15\,x\,.85}{200}} = 0.4949$$

## *To find a confidence interval for Mean (known σ)*

$$E = z_{\alpha/2}\frac{\sigma}{\sqrt{n}}$$

Example: A sample of 5 students were asked if they felt their test was fair. Three said yes. Find the confidence interval given a confidence level of 95% and a σ of 5.

σ = 5, mean = 3, n = 5, Confidence level = .95 $z_{\alpha/2} = 1.96$

$$E = z_{\alpha/2}\frac{\sigma}{\sqrt{n}} = 1.96\frac{5}{\sqrt{5}} = 4.3827 = 4.383$$

## *To find a confidence interval for Mean (unknown σ)*

$$E = t_{\alpha/2}\frac{s}{\sqrt{n}}$$

Example: Find the confidence interval for a sample of 4 students given a sample mean of 6.8, a sample standard deviation of 1 and a confidence level of 95%

$t_{\alpha/2} = 3.182$ from T Chart for df 3 for two tail .05

$$E = t_{\alpha/2}\frac{s}{\sqrt{n}} = 3.182\frac{1}{\sqrt{4}} = 1.591$$

ACADEMIC SUPPORT CENTER
SUCCESS STARTS HERE.

## *Determine Minimum sample size*

## *Proportion ($\hat{p}$ and $\hat{q}$ are known)*

Sample question: 41% of Jacksonville residents said that they had been in a hurricane. How many adults should be surveyed to estimate the true proportion of adults who have been in a hurricane, with a 95% confidence level and an interval of 6%?

$$n = \frac{[z_{\alpha/2}]^2 \hat{p}\hat{q}}{E^2}$$ *proportion ($\hat{p}$ and $\hat{q}$ are known)*

$$n = \frac{[1.96]^2 (.41)(.59)}{.03^2}$$ = 1032.536711 = 1032.536711 = 1033

## *Proportion ($\hat{p}$ and $\hat{q}$ are not known)*

Sample question: Jacksonville residents said that they had been in a hurricane. How many adults should be surveyed to estimate the true proportion of adults who have been in a hurricane, with a 95% confidence level and an interval of 3% points?

$$n = \frac{[z_{\alpha/2}]^2 \bullet 0.25}{E^2}$$ *proportion ($\hat{p}$ and $\hat{q}$ are not known)*

$$n = \frac{[1.96]^2 (.25)}{.03^2}$$ = 1067.1111 = 1067.1111 = 1068

**Note: When finding the minimum sample size, always round up to whole number.**

## *Proportion (known standard deviation of the population σ)*

Sample question: Suppose we want to know the average age of a Florida State College student, plus or minus 0.5 years. We'd like to be 99% confident about our result. From a previous study, we know that the standard deviation for the population $\sigma$ is 2.9.

$$n = \left[\frac{z_{\alpha/2}\sigma}{E}\right]^2$$

$$n = \left[\frac{2.575(2.9)}{,5}\right]^2$$ = 223.054225 = 223.054225 = 224

**Note: When finding the minimum sample size, always round up to whole number.**

ACADEMIC SUPPORT CENTER
SUCCESS STARTS HERE.

# Chapter 8:

## Statistical Hypotheses

The best way to determine whether a statistical hypothesis is true would be to examine the entire population. Since that is often impractical, researchers typically examine a random sample from the population. If sample data are not consistent with the statistical hypothesis, the hypothesis is rejected.

There are two types of statistical hypotheses.

- **Null hypothesis**. The null hypothesis, denoted by $H_0$, is usually the hypothesis that sample observations result purely from chance.
  - ✓ $H_0$ is always =.
- **Alternative hypothesis**. The alternative hypothesis, denoted by $H_1$, is the hypothesis that sample observations are influenced by some non-random cause.
  - ✓ $H_1$, is never =. Options are <, >, ≠.

## Chart for establishing $H_0$: P and $H_1$: P

| Claim | $H_0$: P | $H_1$: P | Comments |
|---|---|---|---|
| P > 5 | $H_0$: P = 5 | $H_1$: P > 5 | |
| P < 5 | $H_0$: P = 5 | $H_1$: P < 5 | |
| P = 5 | $H_0$: P = 5 | $H_1$: P ≠ 5 | If difference between the assumption and the claim is close. For instance, Claim 20% of adults smoke. Survey showed 21% of respondents smoke. |
| P ≠ 5 | $H_0$: P = 5 | $H_1$: P ≠ 5 | If difference between the assumption and the claim is close. For instance, Claim 20% of adults smoke. Survey showed 21% of respondents smoke. |
| p ≥ 5 | $H_0$: P = 5 | $H_1$: P < 5 | $H_1$ is opposite the claim |
| p ≤ 5 | $H_0$: P = 5 | $H_1$: P > 5 | $H_1$ is opposite the claim |

ACADEMIC SUPPORT CENTER
SUCCESS STARTS HERE.

## *Types of Hypothesis Tests - P Value One tail vs two tail*

$H_1$: P < Left Tailed test Actual P value

$H_1$: P > Right-tailed test 1 - actual P value

$H_1$: P ≠ Two tailed test. If test is a 2 tail, you have to double your calculated P value

## *Acceptance/Rejection*

| Condition | Conclusion |
|---|---|
| Original claim does not include equality and you ***reject $H_0$*** because the *p* value is < or = to given Critical value $\alpha$ . | There is sufficient evidence to support the original claim |
| Original claim does not include equality and you ***fail to reject $H_0$*** because the *p* value is > than the given Critical value $\alpha$ . | There is not sufficient evidence to support the original claim |
| Original claim includes equality and you ***reject $H_0$*** because the *p* value is < or = to the given Critical value $\alpha$ . | There is sufficient evidence to warrant rejection of the original claim |
| Original claim includes equality and you ***fail to reject $H_0$*** because the *p* value is > than the given Critical value $\alpha$ . | There is not sufficient evidence to warrant rejection of the original claim |

ACADEMIC SUPPORT CENTER
SUCCESS STARTS HERE.

## *Hypothesis Tests for Proportions (Test Statistic, P value and sample proportion).*

$$z = \frac{\hat{p} - p}{\sqrt{\frac{pq}{n}}}$$

Example: In sampling 200 people, we found that 30% of them favored a certain candy. Use α = 10% to test the hypothesis that the proportion of people who favored that candy is less than 35%.

Solution: This represents a one-sample test of proportion. So we use the "**1-PropZTest**" function. The sample proportion is 30% or $p = 0.30$, and the hypothesized claim is $p \geq 0.35$. Therefore, the hypotheses are $H_0$: $p = 0.35$ and $H_1$: $p < 0.35$. This is a two tail test because the clam includes an equal sign.

[NOTE: If the p-value < α, reject the null hypothesis; otherwise, do not reject the null hypothesis].

$$z = \frac{\hat{p} - p}{\sqrt{\frac{pq}{n}}} = \frac{.30 - .35}{\sqrt{(.35)(.65)/200}} = -1.48 \quad P = .0694$$

This is a left tail test because ***$H_1$: P <*** so P =.0694

***P > than α so fail to reject the null hypothesis***

## *Hypothesis Tests for Proportions for a Mean (known σ)*

$$z = \frac{\bar{x} - u}{\sigma / \sqrt{n}}$$

**Example:** A sample of size 200 has a mean of 20 and a standard deviation of 16 and *σ = 6*. Test the hypothesis claim that the population mean is not equal to19.2 (α =10% level of significance).

$$z = \frac{\bar{x} - u}{\sigma / \sqrt{n}} = \frac{19.2 - 20}{6 / \sqrt{200}} = -1.8856 \quad P = .02968 \text{ from chart}$$

This is a two tail test ($H_1$: P ≠ ) so P = 2 x .02968 = .05936

***P < than α so reject the null hypothesis***

## *Using the T-Chart*

***Example:*** *A researcher claims that the mean speed of a Miss Williams tennis serve is 125 mph. Therefore, $H_0 = 125$ and the alternate hypothesis is $H_1 \neq 125$. Assume that data is normally distrusted for a sample test of 40 serves and the value of α is unknown. Find the critical values for the hypothesis test with a significance level of 0.05. This is a two tail test because equal is included in the claim.*

*Go to the Table 3 Distribution Critical t values. Look in the row for a degree of freedom (df) of 39 (40-1) and the column for two tail significance level of 0.05. The answer is ± 2.023.*

**This is a two tail.**

Under two tail the values are:

| Two Tail | 0.01 | 0.02 | 0.05 | 0.10 | 0.20 |
|---|---|---|---|---|---|
| df 39 | 2.708 | 2.426 | ***2.023*** | 1.685 | 1.304 |

***In the row for degree of freedom of 39, the number on the line for two tail of 0.05.***

***Example:*** *A researcher claims that the mean speed of a Miss Williams tennis serve is > 125 mph. Therefore, $H_0 = 125$ and the alternate hypothesis is $H_1 > 125$. Assume that data is normally distrusted for a sample test of 40 serves and the value of α is unknown. Find the critical values for the hypothesis test with a significance level of 0.05. This is a one tail test because equal is not included in the claim.*

*Go to the Table 3 Distribution Critical t values. Look in the row for df is 39 (40-1) and the column for one tail significance level of 0.05. The answer is 1.685.*

| OneTail | 0.005 | 0.01 | 0.025 | 0.05 | 0.10 |
|---|---|---|---|---|---|
| df 39 | 2.708 | 2.426 | 2.023 | ***1.685*** | 1.304 |

## *The P-value for a right-tailed test when the given test statistic is not on the chart.*

Example with n = 28 and test statistic t = 3.026.

The degree of freedom is 28 - 1 = 27. This is a one tail test.

On the t-Distribution chart go to the row for degree of freedom of 27, the highest number on this line, 2.771 corresponds to a one tail of 0.005.

| One Tail | 0.005 | 0.01 | 0.025 | 0.05 | 0.10 |
|---|---|---|---|---|---|
| df 27 | 2.771 | 2.473 | ***2.052*** | 1.703 | 1.314 |

The $t = 3.026$ given in the problem is higher than the highest value of 2.771 for .005, therefore the probability must be less than 0.005.

ACADEMIC SUPPORT CENTER
SUCCESS STARTS HERE.

# *Hypothesis Tests for a Mean (unknown σ)*

## *Find test statistic and p value of a T-Test*

**Example:** A sample of size 20 has a mean of 110 and a standard deviation of 16. Use the TI-83 calculator to test the hypothesis claim that the population mean is greater than 100 with a level of significance of $\alpha$ = 5%.

$$t = \frac{\bar{x} - u}{s/\sqrt{n}} = \frac{110-100}{16/\sqrt{20}} = 2.7951$$

This value falls between .005 and .01 for a one tail with a df of 19.

Original hypothesis claim that the population mean is greater than 100 does not include equality and you reject $H_0$ because the *p* value is < or = to given Critical value $\alpha$ . There is sufficient evidence to support the original claim.